Name _____ Date _____

Use a protractor or a calculator to fill in the boxes below. Follow the example in the first box.

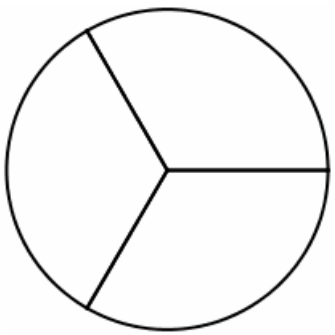	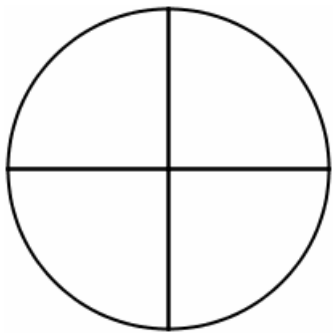	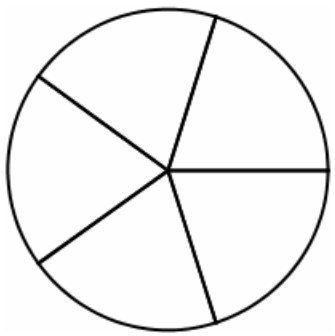	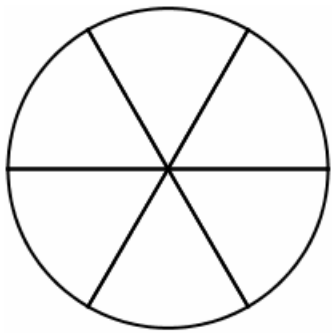
$\frac{1}{3} circle = 120°$ $360° \div 3 = 120°$ $\frac{1}{3} = \frac{120}{360}$			

Copyright 2006 by Leone Learning Systems. All rights reserved.

Name _____ Date _____

Use a protractor or a calculator to fill in the boxes below.

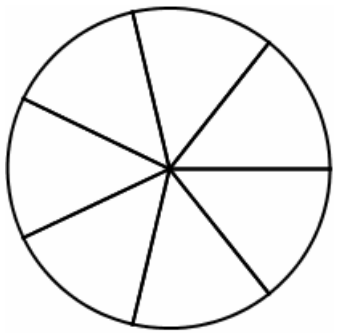	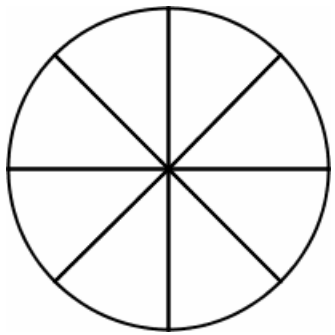	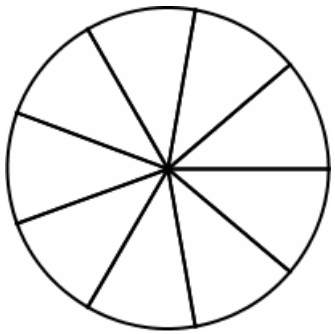	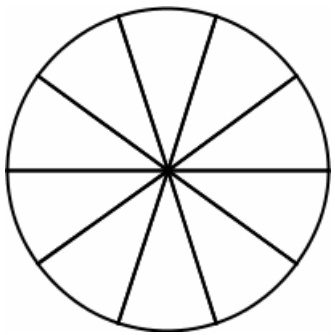

Copyright 2006 by Leone Learning Systems. All rights reserved.